Printable worksheet for
www.cool-math.co.uk/shape-store/

Shape Store

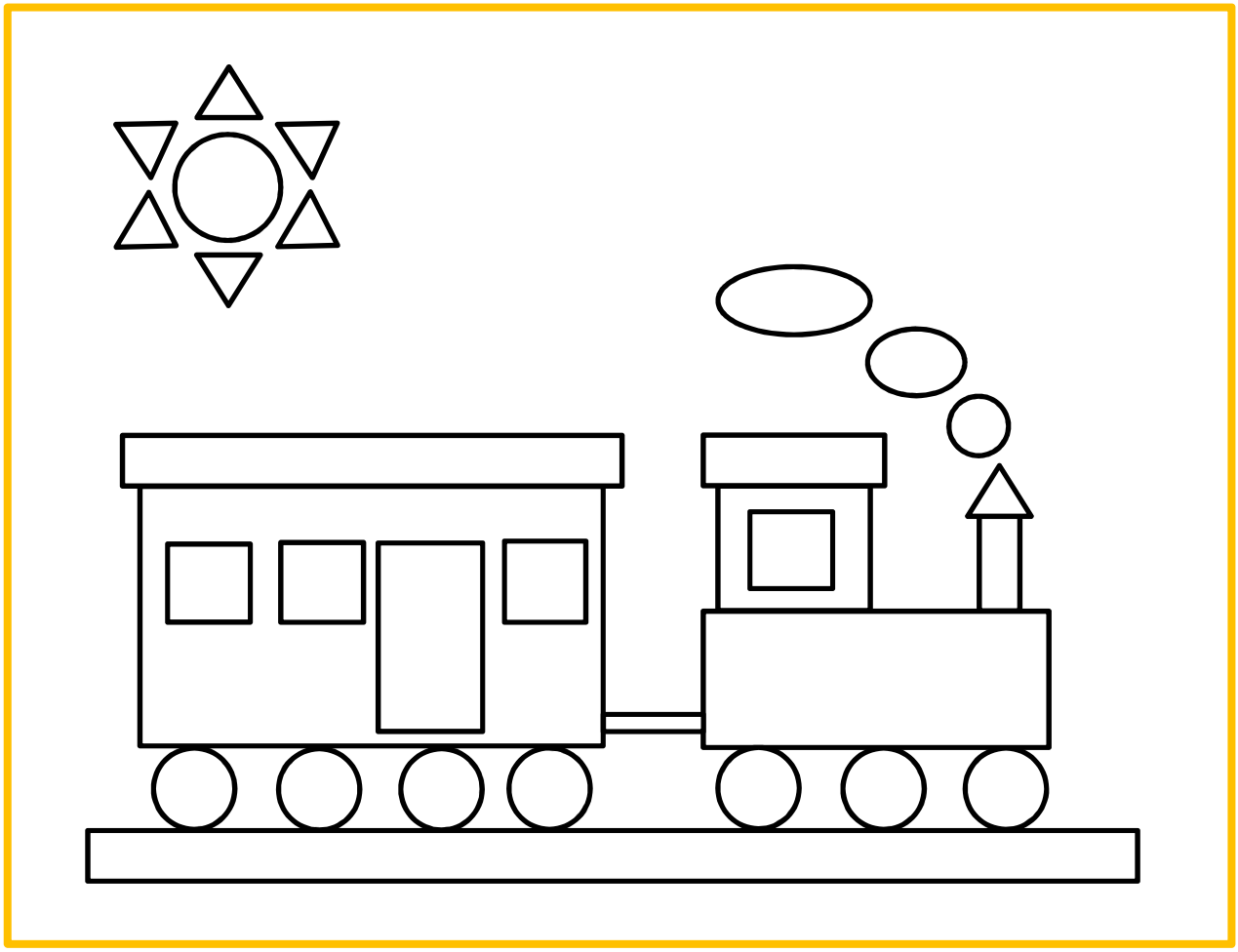

Count up the number of each shape in the picture below and fill in the boxes below.

Number of circles:	Number of ovals:	Number of triangles:	Number of squares:	Number of rectangles:

© What2Learn Ltd 2013 for www.cool-math.co.uk