Printable worksheet for
www.cool-math.co.uk/big-sea-count/

Big Sea Count

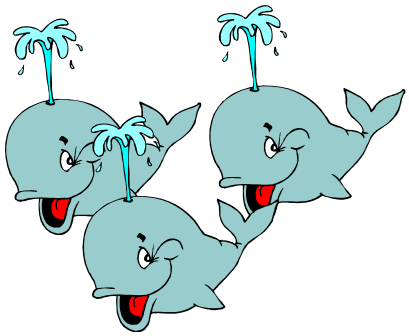

Count the number of each of the undersea creatures and then circle the correct number. Then practice writing the number on the grey line.

2 3 4

_____

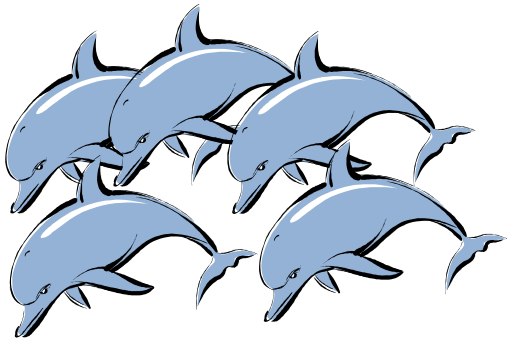

5 6 7

_____

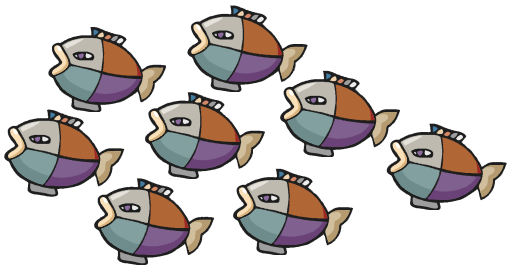

6 8 9

_____

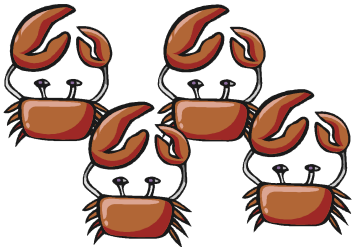

2 3 4

_____

© What2Learn Ltd 2013 for www.cool-math.co.uk